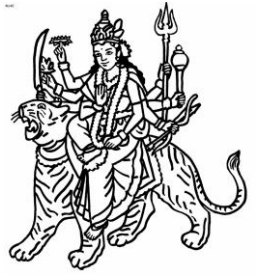

Advanced Kids Series

Second Terminal Evaluation - 2077

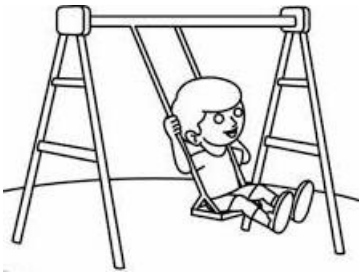

Subject : Maths L K G

Name : ..... Roll No. .....

१) जोडा मिलाउनुहोस् :

१० + १	१२ _____
१० + २	११ _____
१० + ३	१४ _____
१० + ४	१३ _____
१० + ५	१६ _____
१० + ६	१५ _____
१० + ७	१८ _____
१० + ८	१७ _____
१० + ९	२० _____
१० + १०	१९ _____

२) ठीक शब्दमा गोलो घेरा (◯) लगाउनुहोस् ।

११	[एघार	बाह्र	तेह्र]
१२	[एघार	बाह्र	तेह्र]
१३	[एघार	बाह्र	तेह्र]
१४	[चौध	पन्ध्र	सोह्र]
१५	[चौध	पन्ध्र	सोह्र]
१६	[चौध	पन्ध्र	सोह्र]
१७	[सत्र	अठार	उन्नाइस]
१८	[सत्र	अठार	उन्नाइस]
१९	[सत्र	अठार	उन्नाइस]
२०	[अठार	उन्नाइस	बीस]

3)

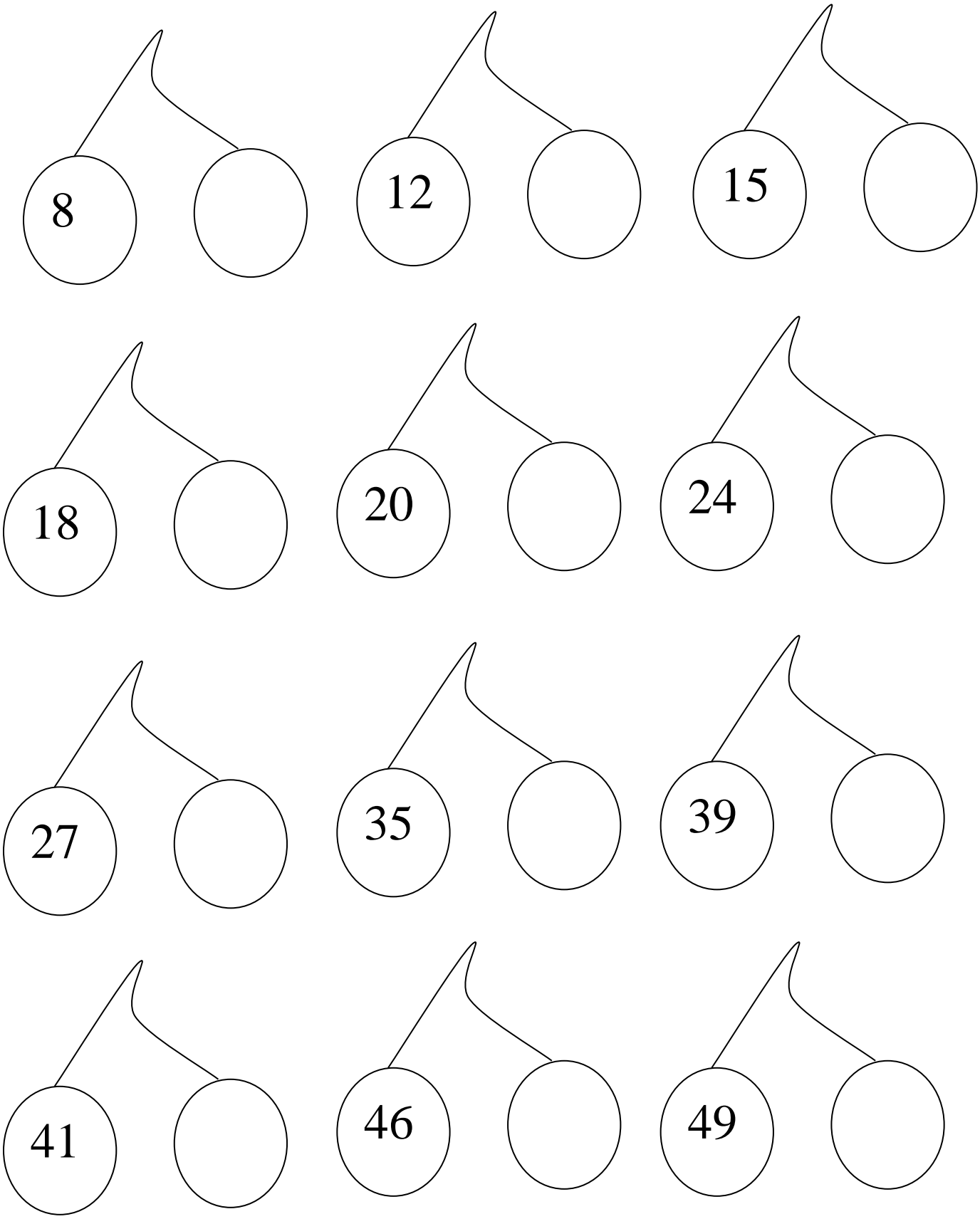

What comes after?

4)

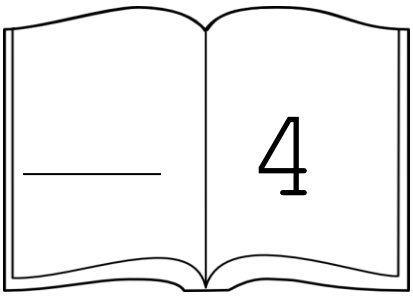

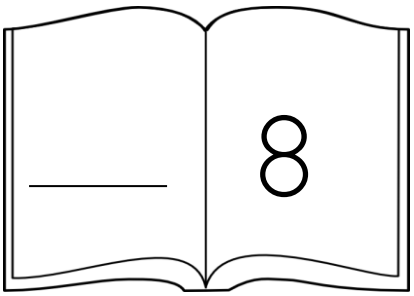

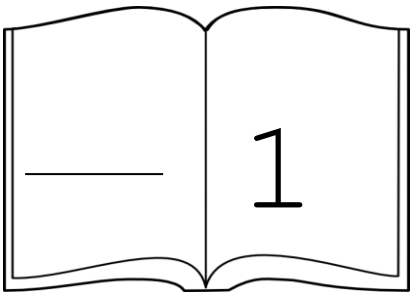

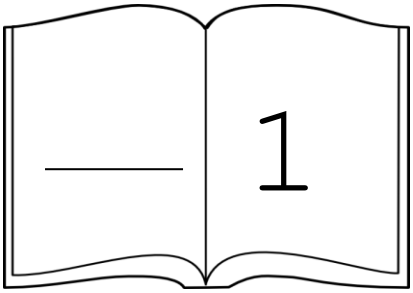

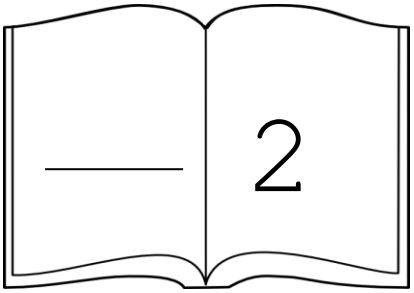

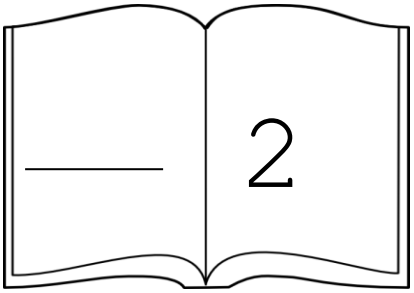

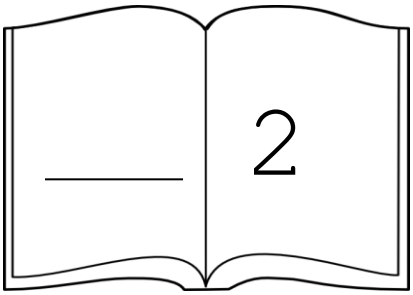

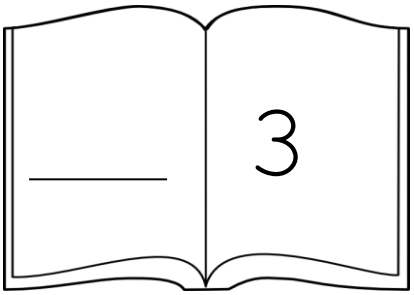

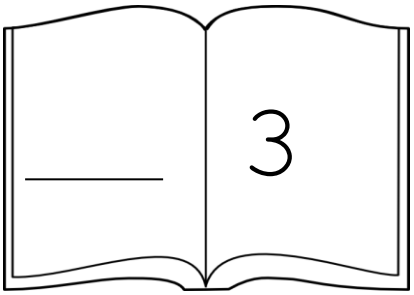

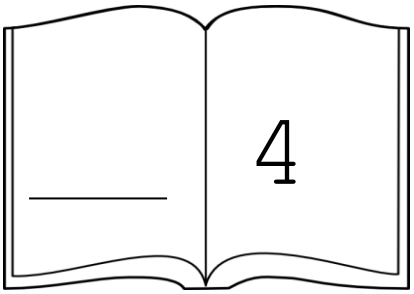

Write the number that comes before.

५)

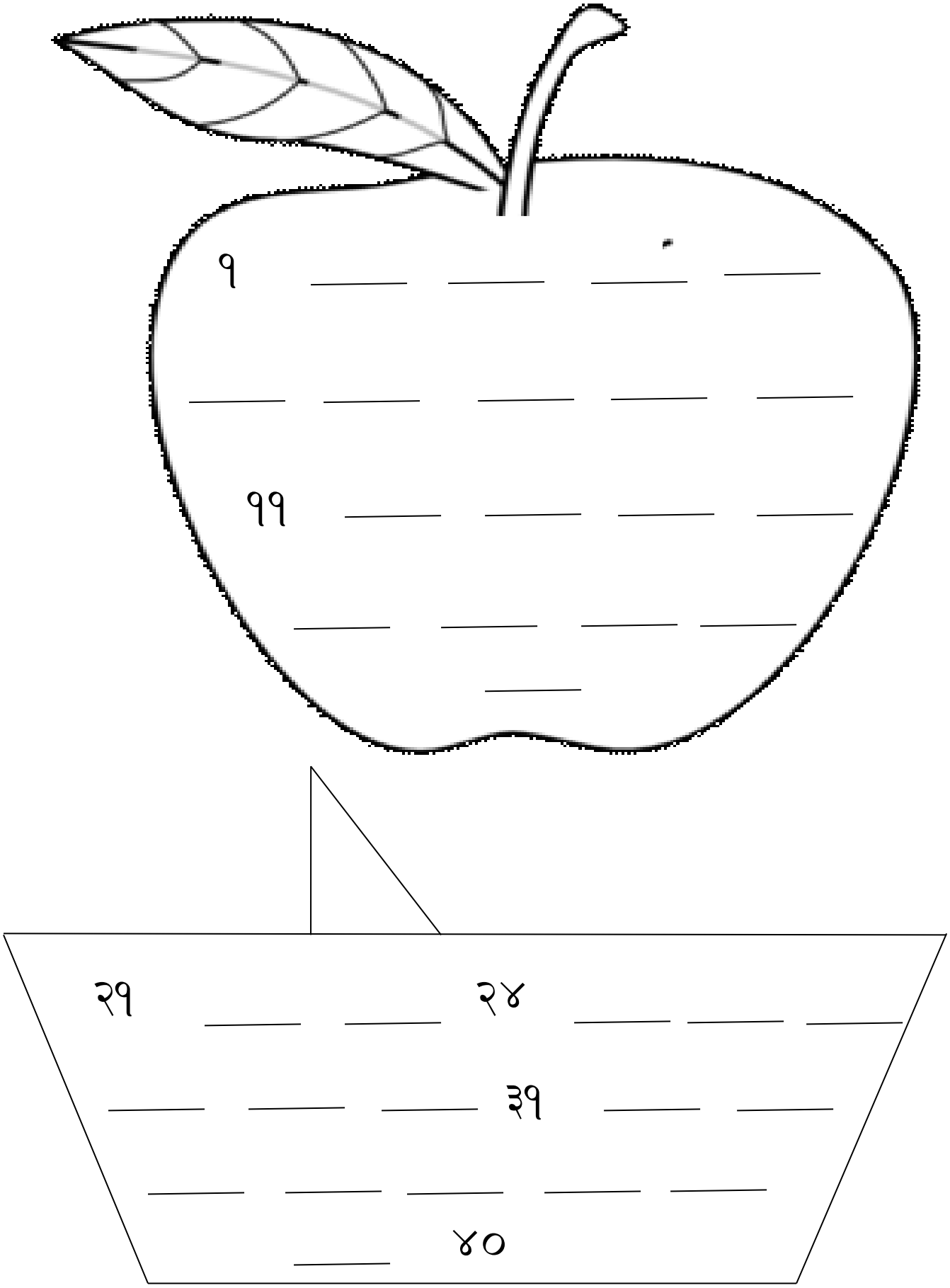

छुटेका अङ्कहरू क्रमैसँग लेख्नुहोस् ।

6) Count the fingers, write the correct number and number name.

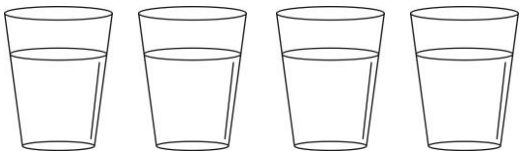

+

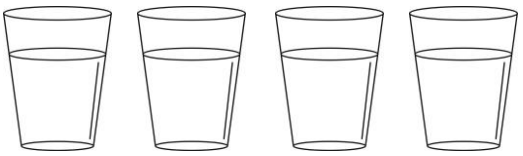

☐ + ☐ = ☐

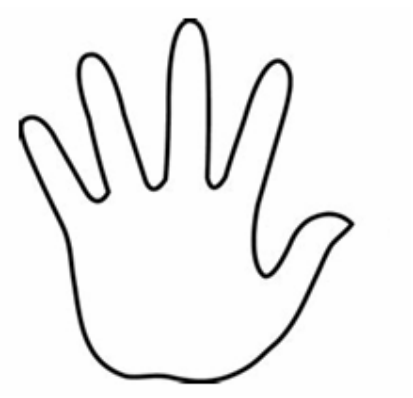

+

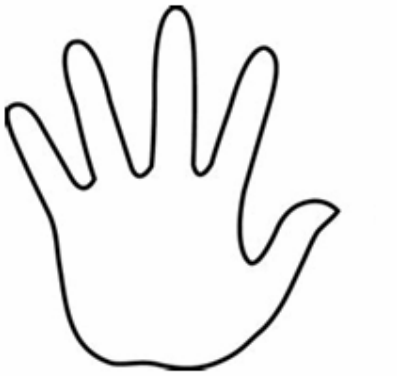

☐ + ☐ = ☐

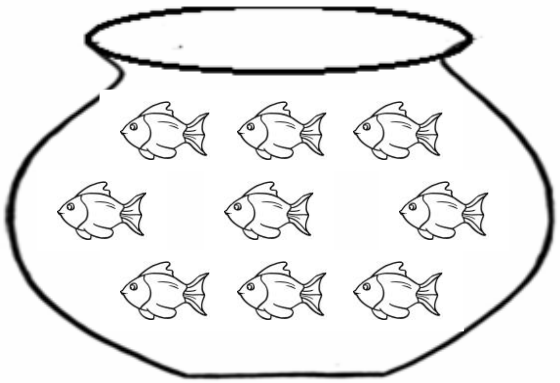

+

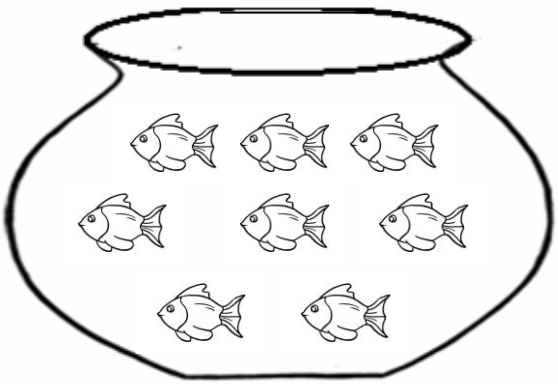

☐ + ☐ = ☐

७) आकारहरू गन्नुहोस् , जोड्नुहोस् र जम्मा सङ्ख्या लेख्नुहोस् ।

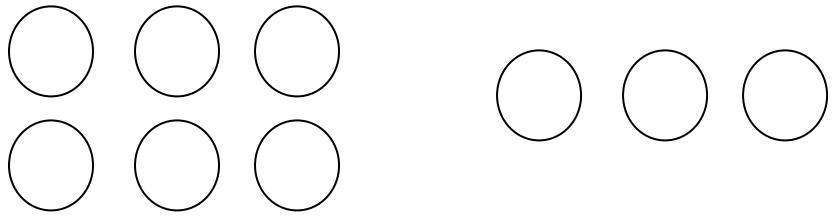

६ + ३ = ☐

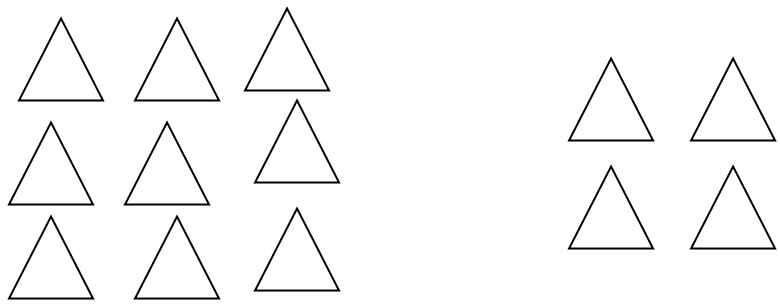

९ + ४ = ☐

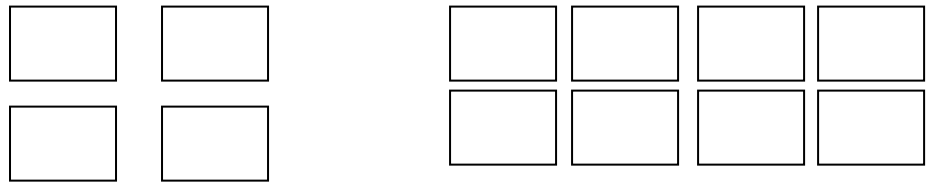

४ + ८ = ☐

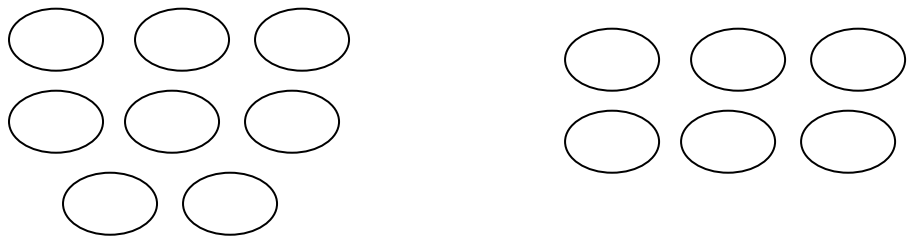

८ + ६ = ☐

8) Write the number that is one more than the given number.

+1

20

+1

21

+1

22

+1

23

+1

24

+1

25

+1

26

+1

27

+1

28

+1

29

9)

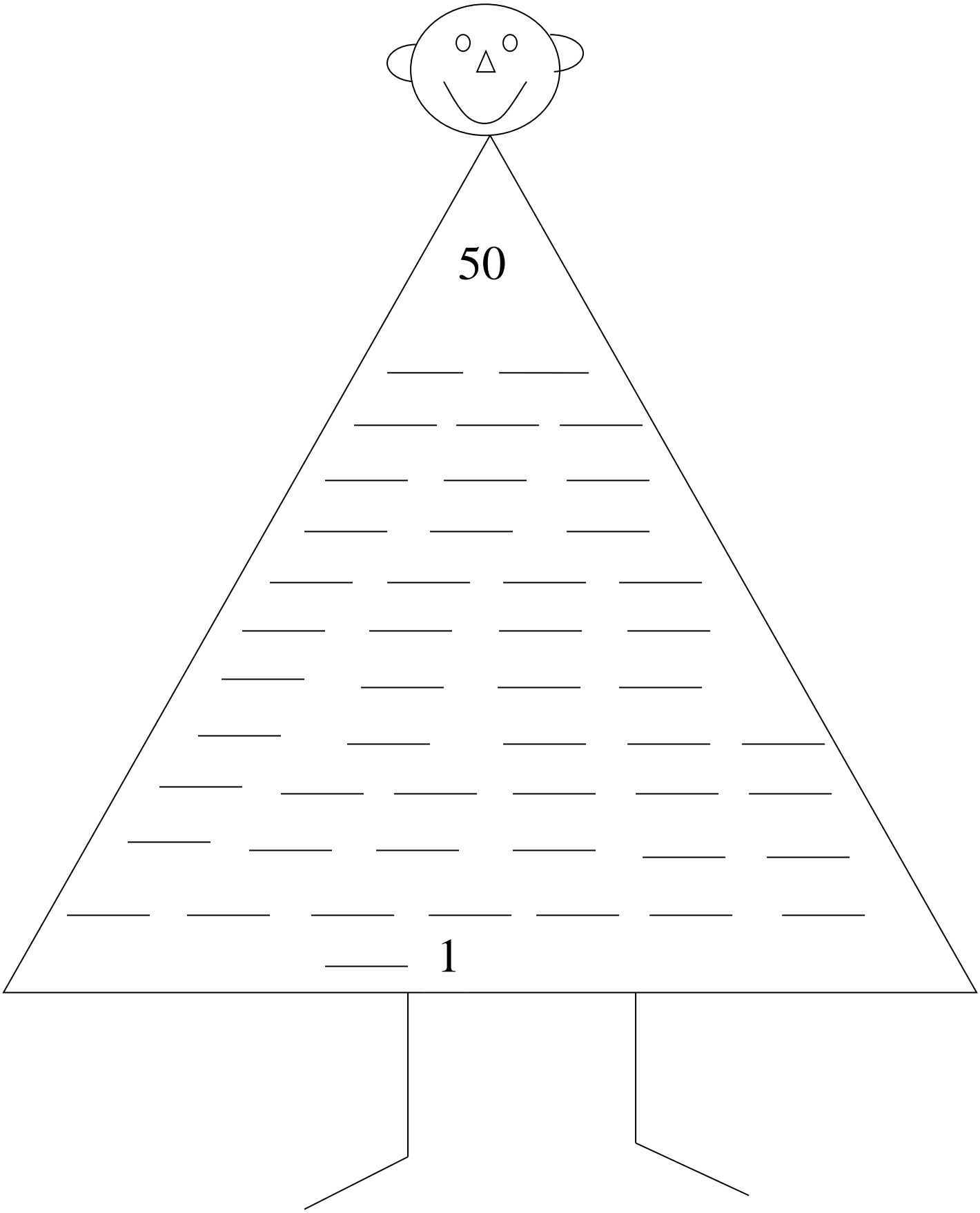

Write the numbers backwards from 50 to 1 inside the triangle.

10. Write the number names inside the box.

20 _____

25 _____

30 _____

37 _____

39 _____

41 _____

44 _____

50 _____

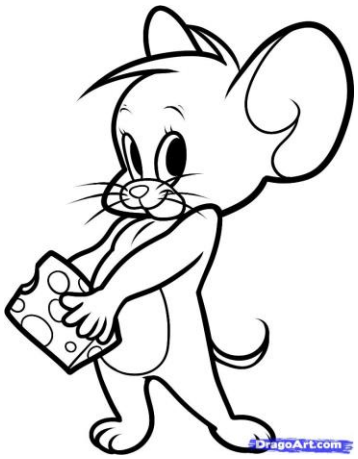